Name: _____ Date: _____

Area of polygons worksheet

Find the area of the shapes when their vertices are given.

1 a.

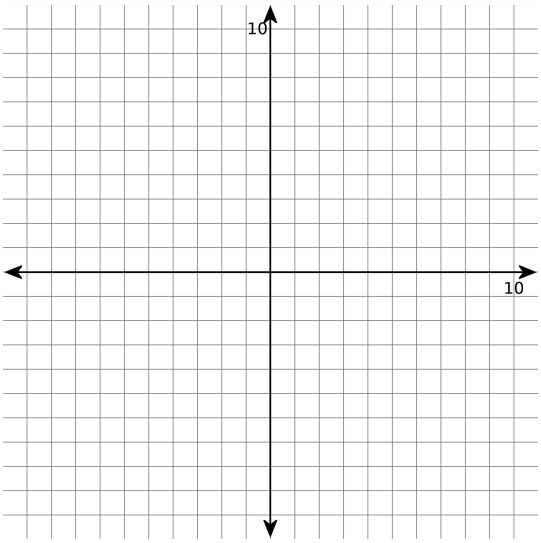

triangle with vertices (4, -8), (4, 2), and (-8, -8).

1 b.

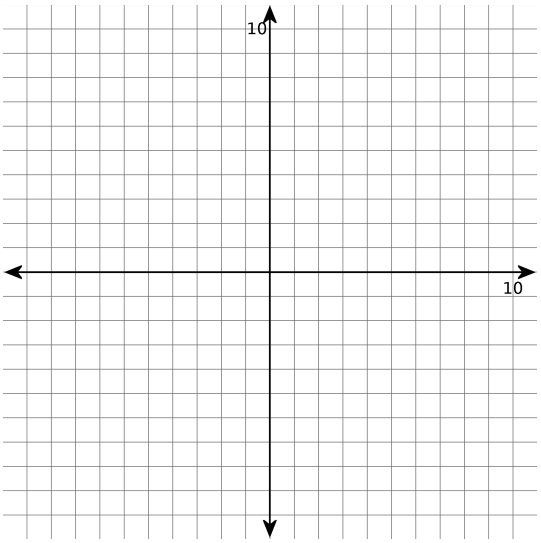

parallelogram with vertices (-1, 0), (5, 8), (5, 4), and (-1, -4).

2 a.

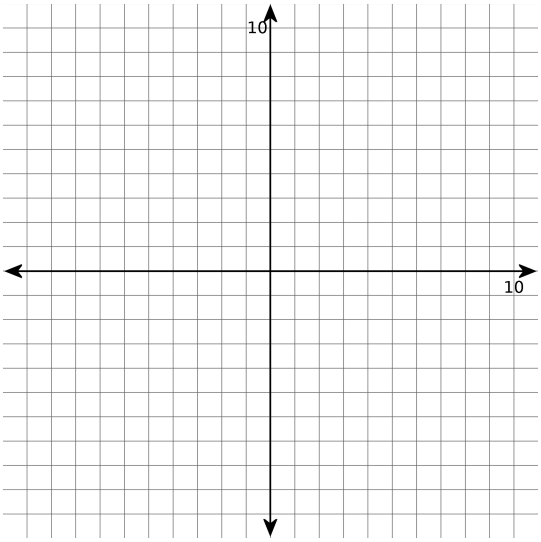

triangle with vertices (10, 5), (10, 1), and (-6, 5).

2 b.

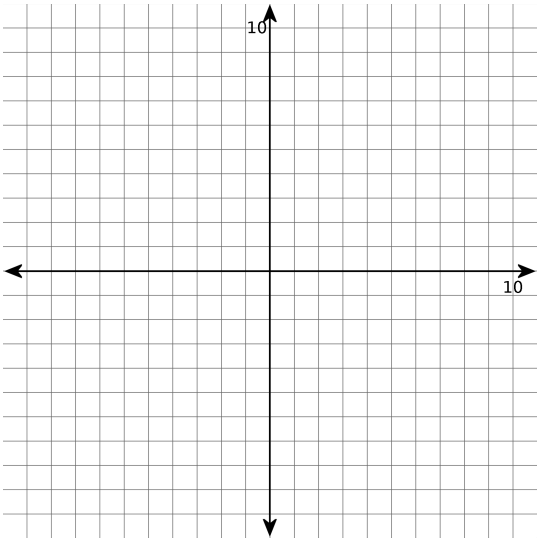

parallelogram with vertices (-7, 3), (5, 10), (5, 2), and (-7, -5).

Copyright Homeschoolmath.net - **www.HomeschoolMath.net/worksheets**. *Permission to copy:* You are free to copy this worksheet to any number of students for their mathematics work. Do not distribute on websites, books, or any such material without permission.